Shark Sizes

Choose six sharks to research and fill in the graph with their sizes. Cut out the chart and add to your lapbook.

60 feet						
55 feet						
50 feet						
45 feet						
40 feet						
35 feet						
30 feet						
25 feet						
20 feet						
15 feet						
10 feet						
5 feet						
Size ↑ Type →						

Types of Sharks

Cut out each piece and stack them in size order (cover on top, longest piece on bottom). Write information about each type of shark.

Carpet

Hammerhead

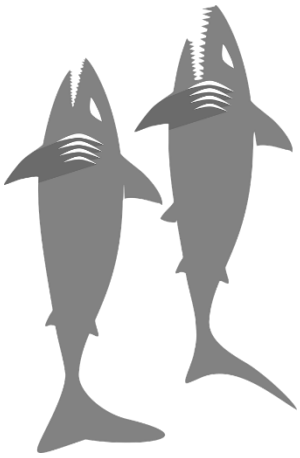

Types of sharks

Mackerel

Requiem