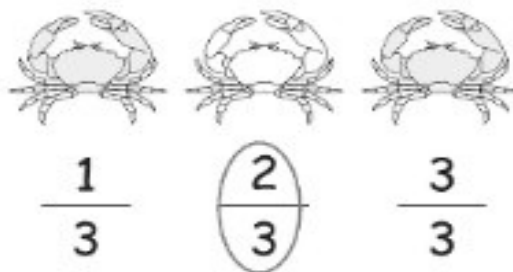
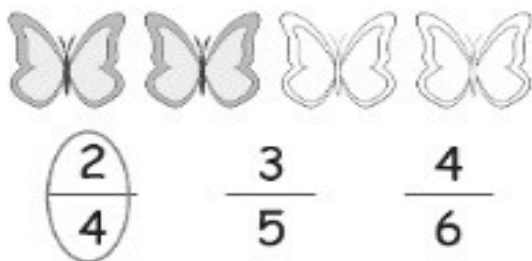




Fractions of a Group

A. Circle the fraction that represents the shaded part of each group.



B. Write the fraction that represents the shaded part of each group.

