DAY 27

Name _____

Making Change & Equal Parts

A. For each item you buy, determine how much change you would receive.

You buy	You pay	You receive
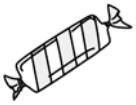 $0.10	$1.00	
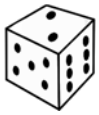 $0.27	$1.00	
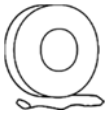 $0.36	$1.00	
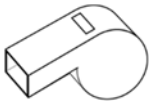 $0.55	$1.00	
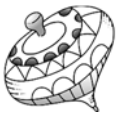 $0.73	$1.00	
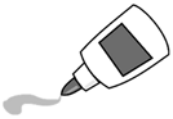 $0.99	$1.00	

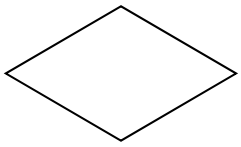

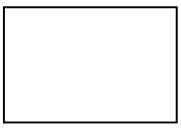

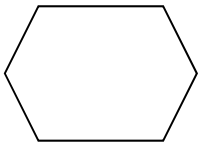

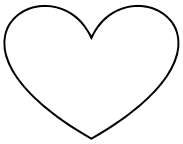

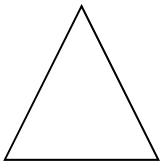

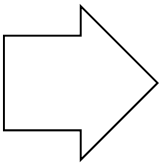

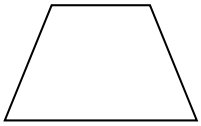

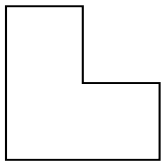

B. Draw a line to cut each shape into two equal parts.