DAY 122

Name _____

Time Passages: To the Hour

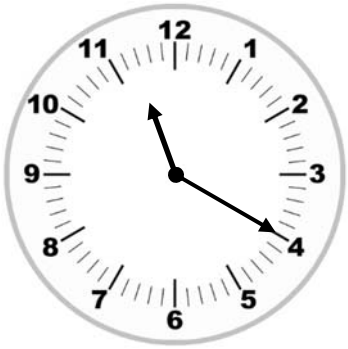

Write the time under the clock on the left. Read the word problem and write the new time and then draw the time on the blank clock.

In 2 hours
the time will be

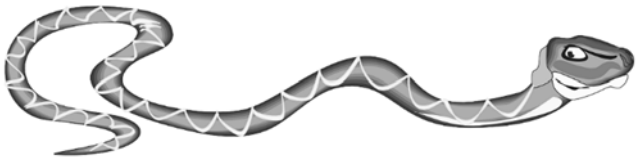

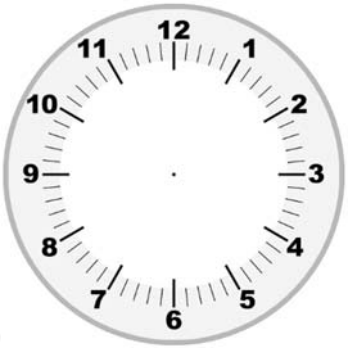

: _____ : _____

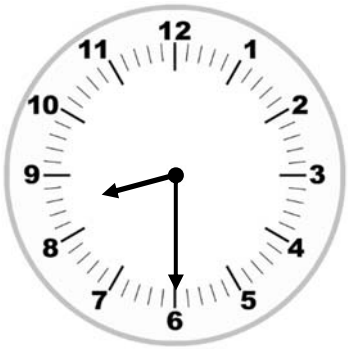

3 hours ago
the time was

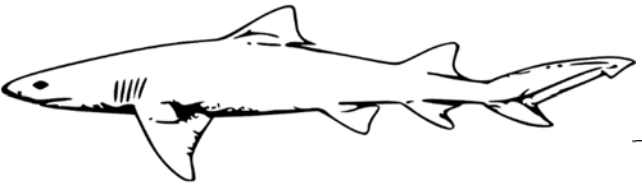

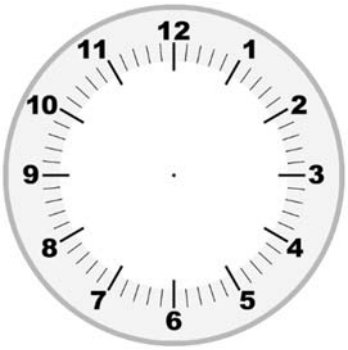

: _____ : _____

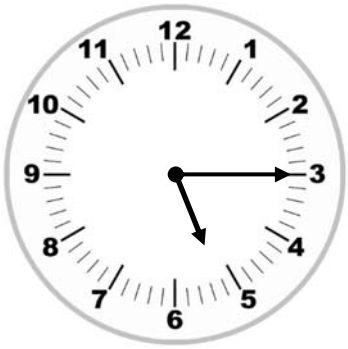

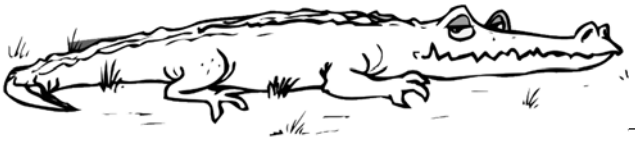

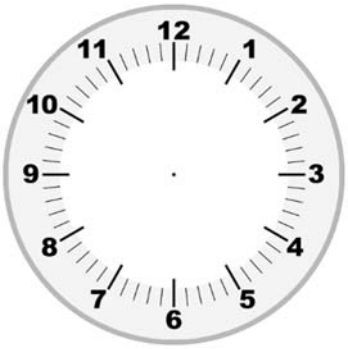

In 6 hours
the time will be

: _____ : _____